Reading the Time: o'clock

Write the time shown on each clock.

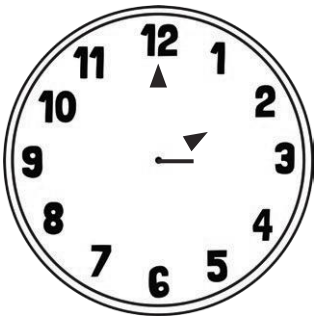

_____ o'clock

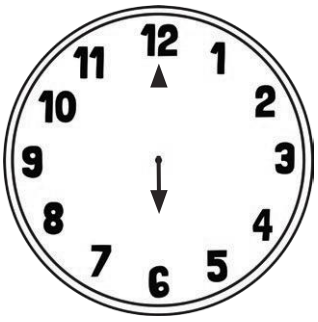

_____o'clock

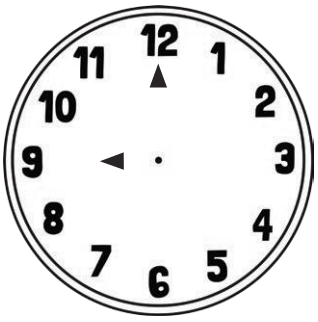

_____o'clock

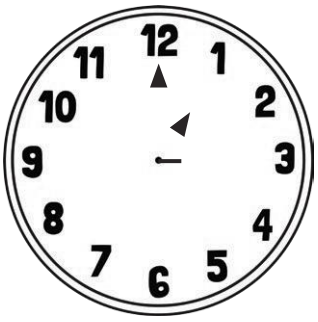

_____o'clock

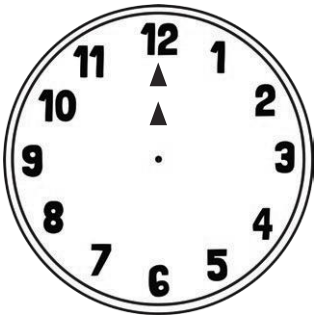

_____ o'clock

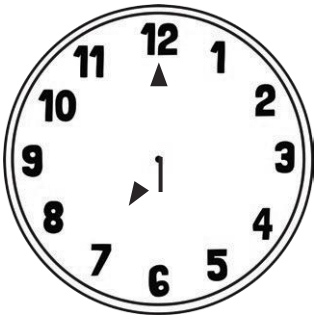

_____o'clock

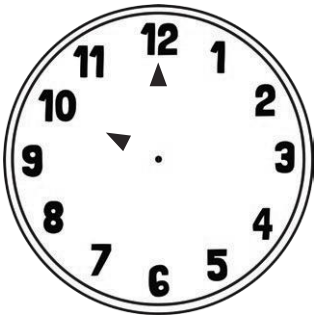

_____o'clock

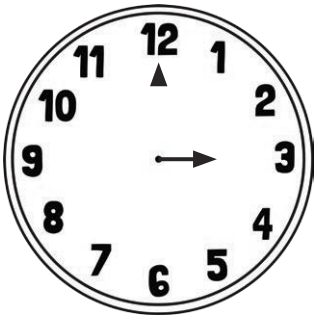

_____o'clock

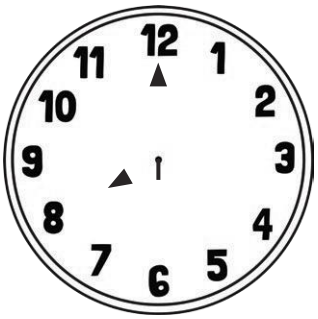

_____ o'clock

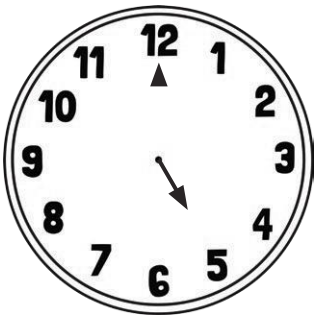

_____o'clock

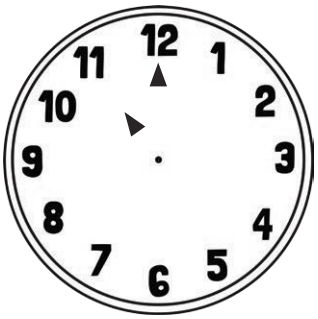

_____o'clock

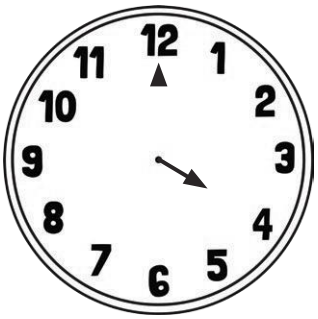

_____o'clock

Drawing the Time: o'clock

Draw the time on each clock.

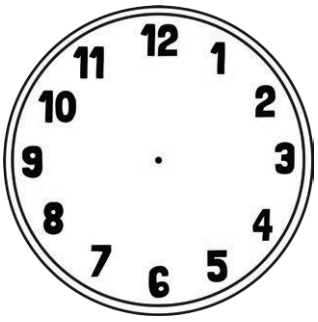

5 o'clock

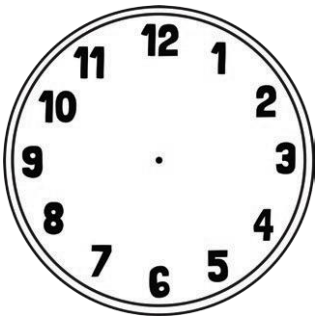

11 o'clock

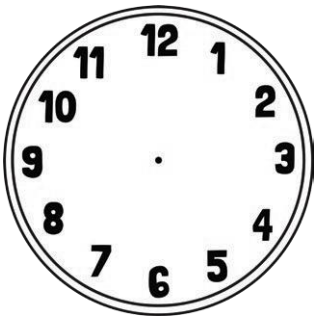

4 o'clock

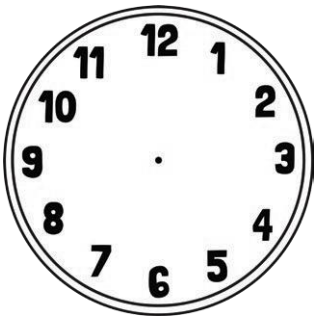

9 o'clock

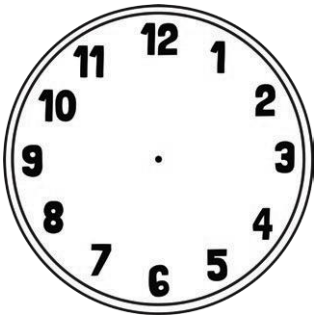

1 o'clock

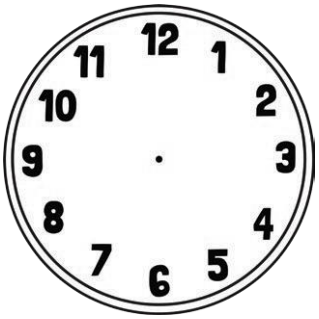

10 o'clock

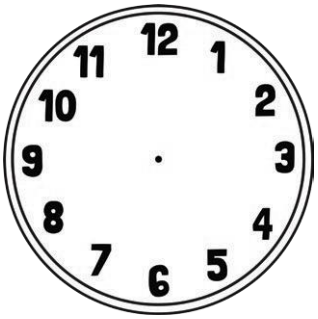

2 o'clock

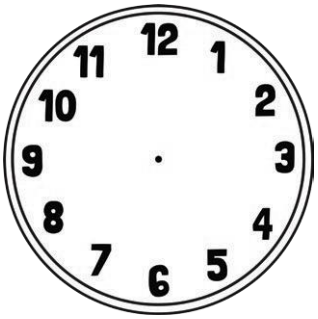

6 o'clock

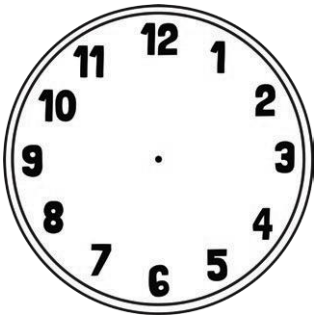

3 o'clock

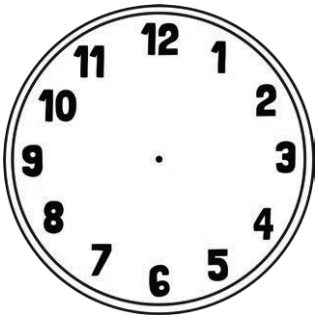

8 o'clock

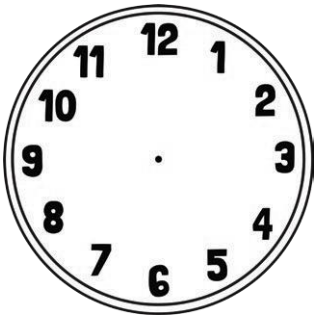

12 o'clock

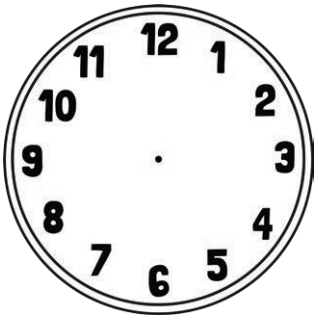

7 o'clock

Reading the Times: Half Past

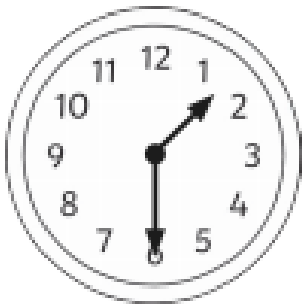

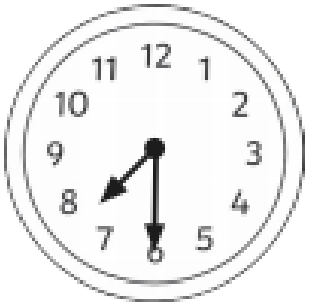

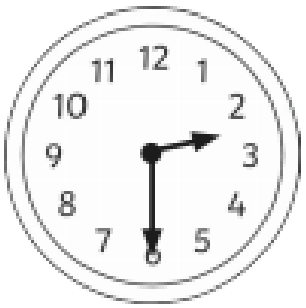

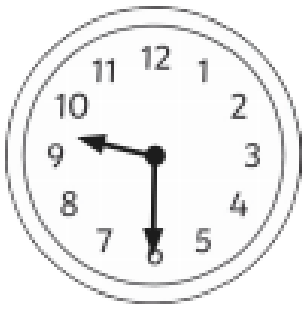

Write the times underneath each clock:

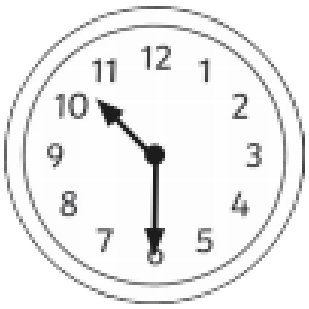

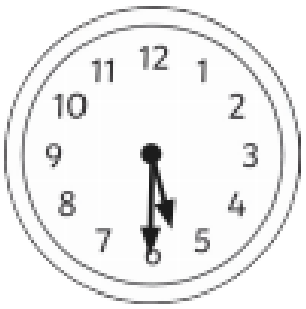

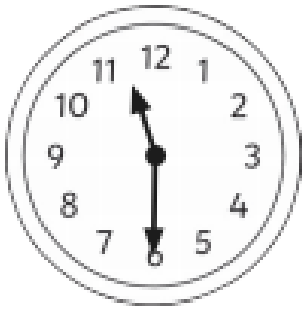

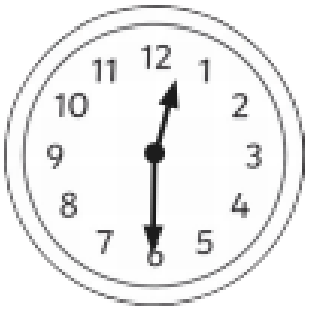

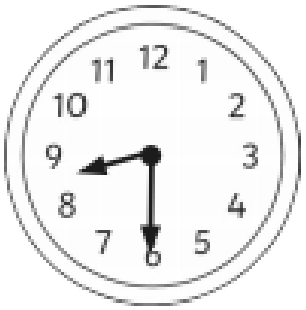

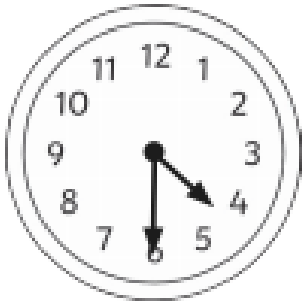

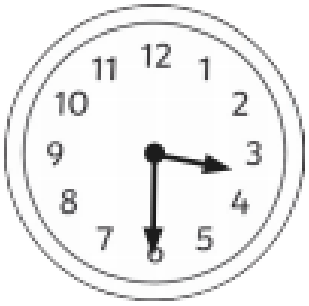

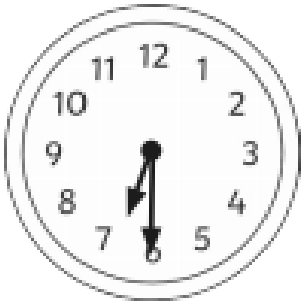

Drawing the Times: Half Past

Draw the times underneath each clock:

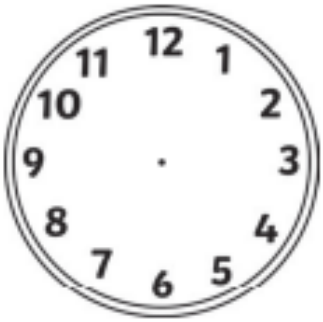

half past 2

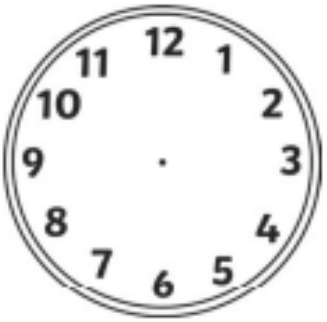

half past 5

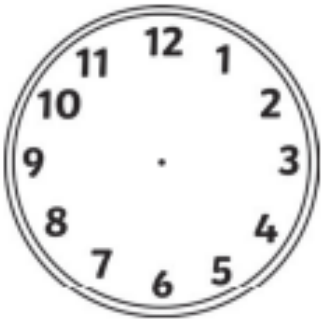

half past 10

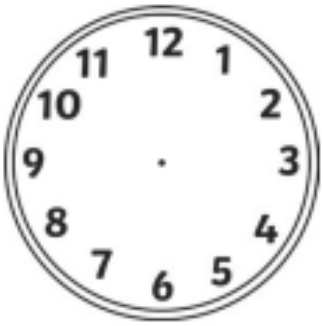

half past 8

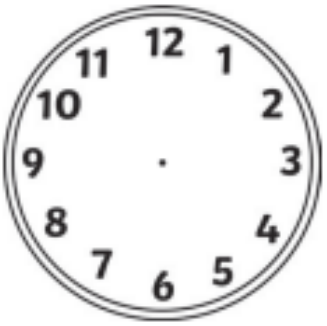

half past 12

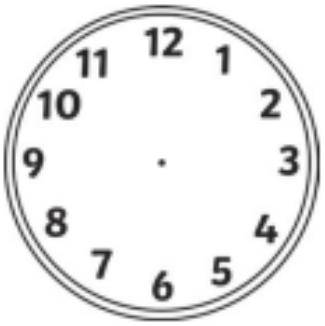

half past 3

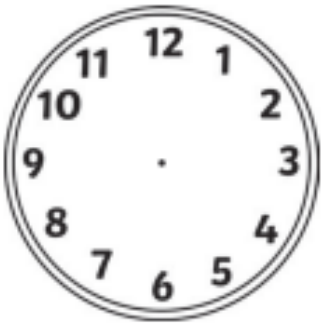

half past 9

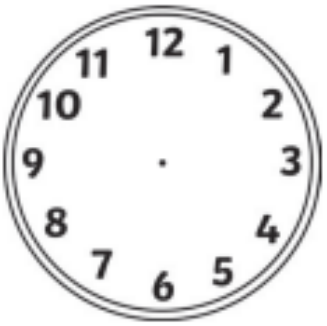

half past 7

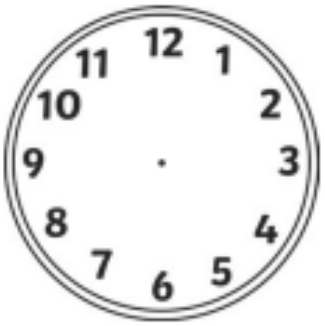

half past 1

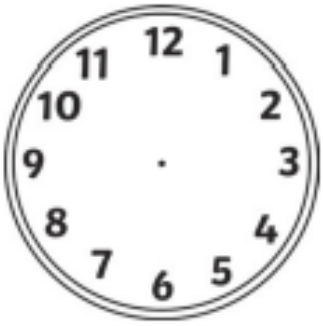

half past 4

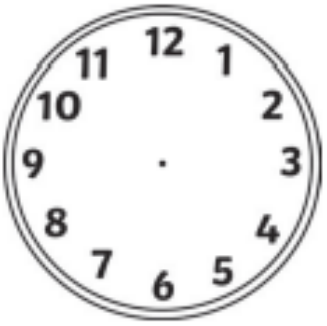

half past 11

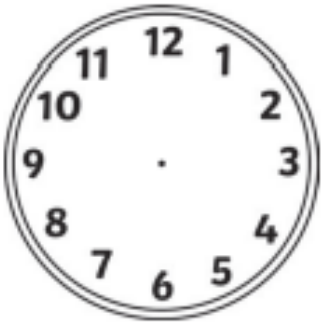

half past 6

Reading the Times: Quarter Past and Quarter To

Write the times underneath each clock:

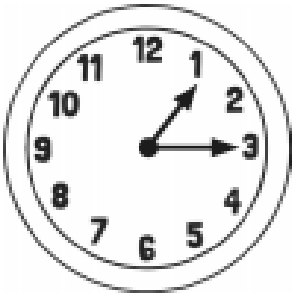	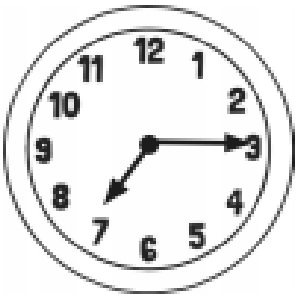	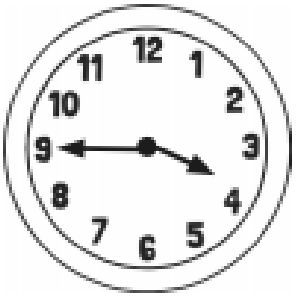
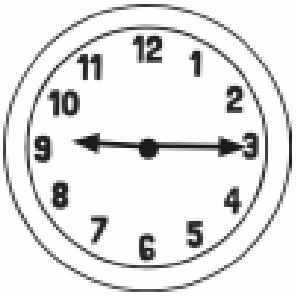	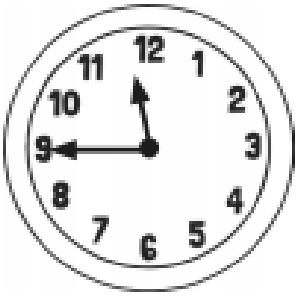	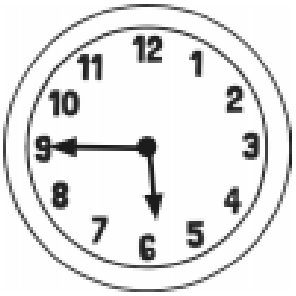
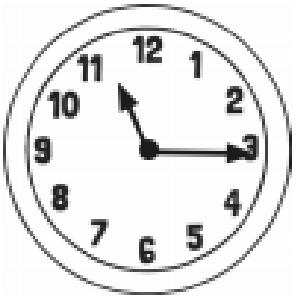	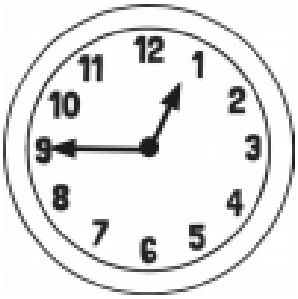	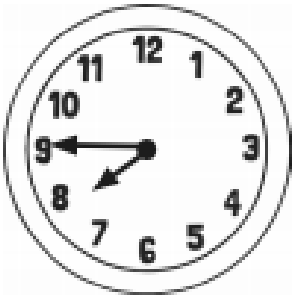
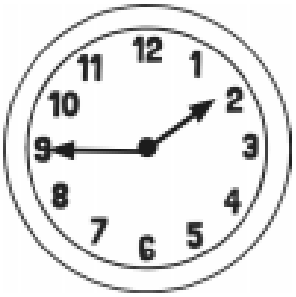	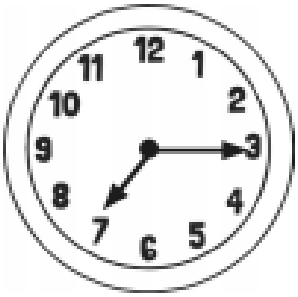	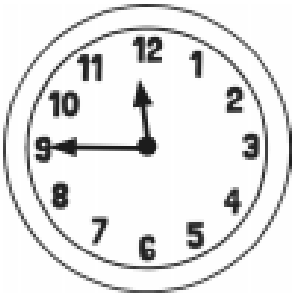

Drawing the Times: Quarter Past and Quarter To

Draw the time on each clock.

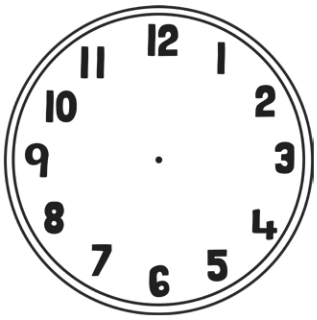

quarter past 9

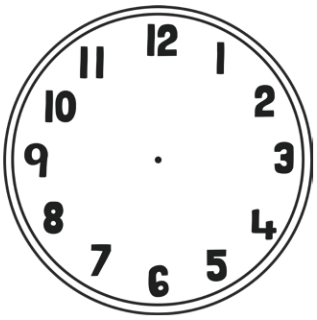

quarter past 3

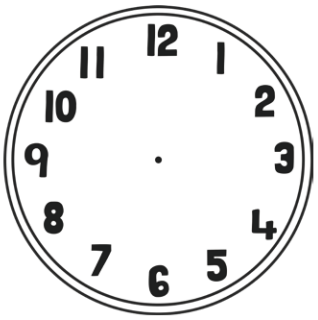

quarter to 5

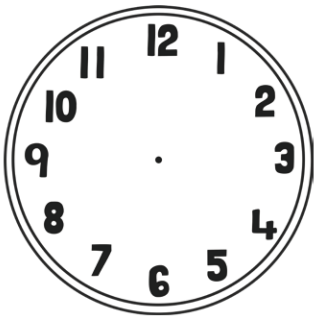

quarter past 2

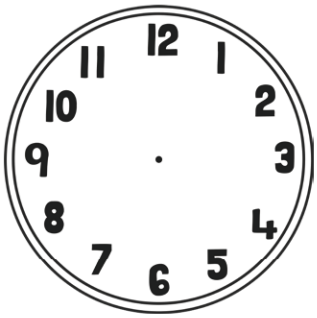

quarter past 7

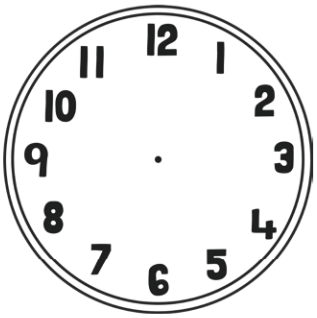

quarter to 8

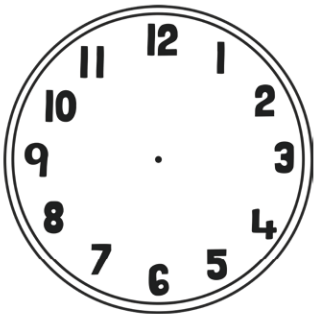

quarter past 10

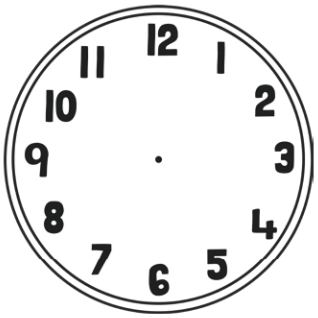

quarter to 12

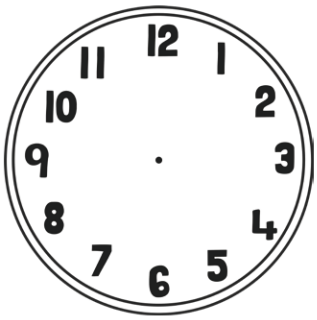

quarter past 4

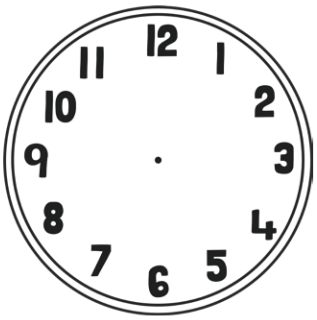

quarter past 11

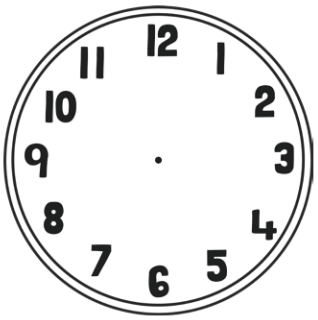

quarter to 6

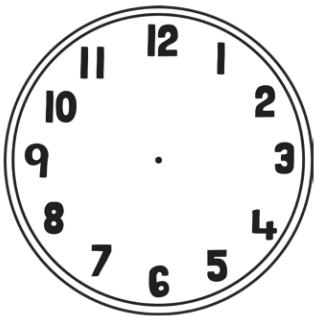

quarter to 1