Regular and irregular polygons

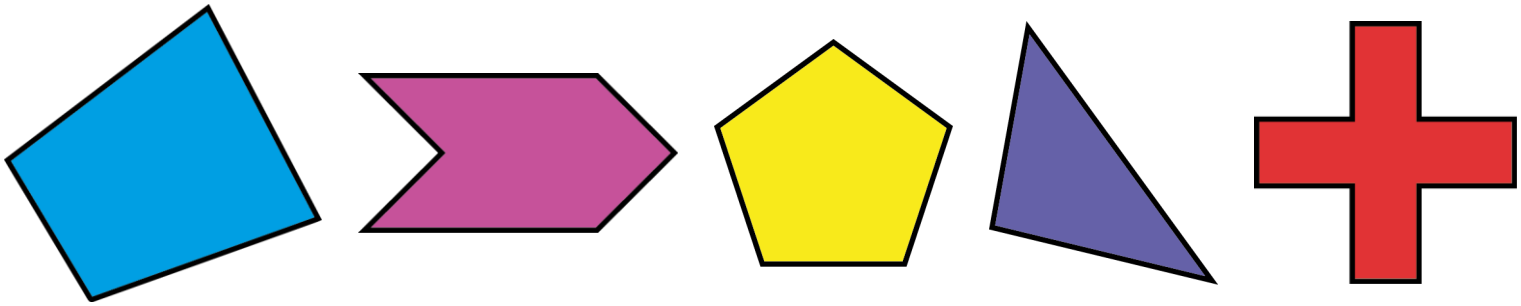

twinkl.co.uk

Regular Polygons

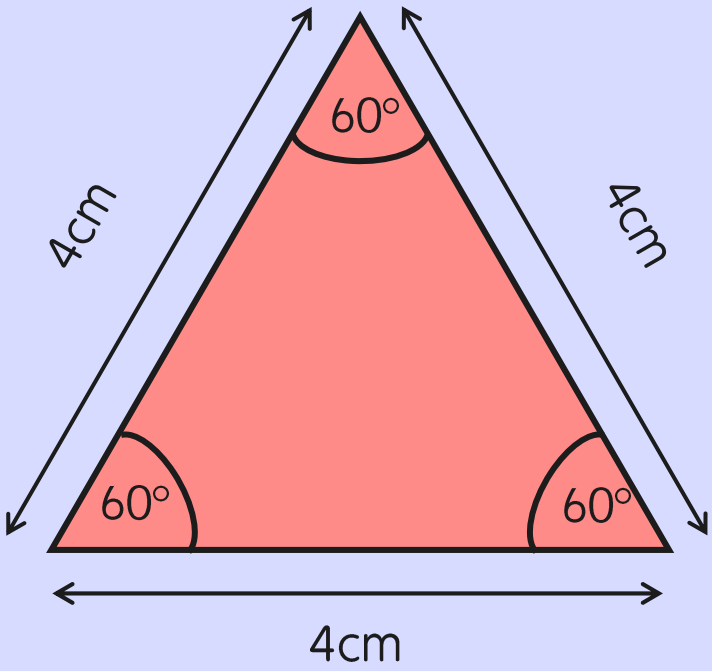

A **regular** polygon is a 2D shape where all the **angles** are **equal** and the **lengths** of the sides are **equal**.

twinkl.co.uk

Regular Polygons

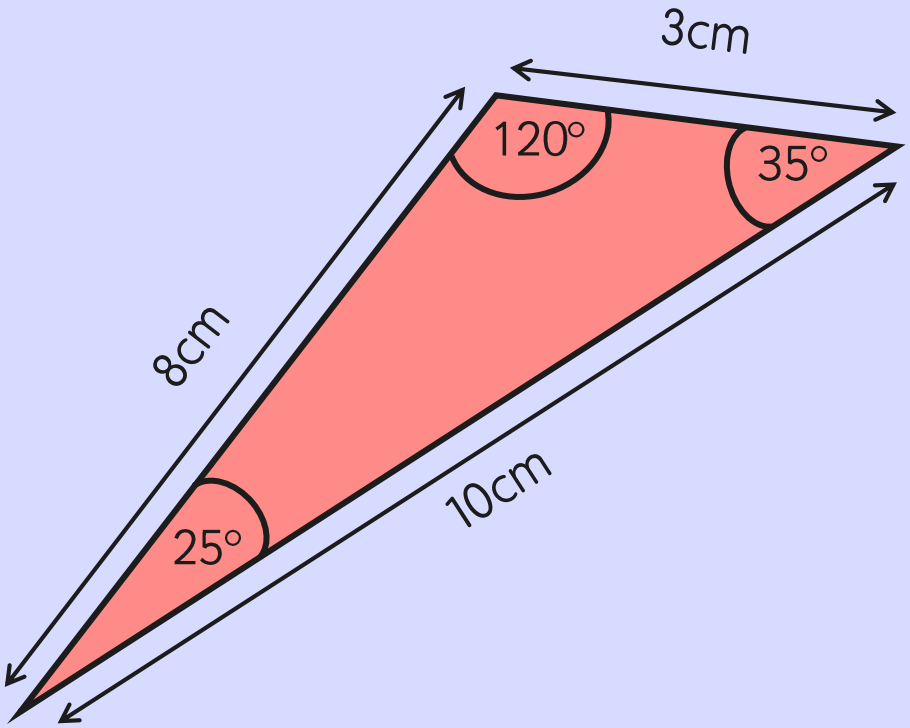

An **irregular** polygon is a 2D shape which **does not** have all sides equal and all angles equal.

twinkl.co.uk

Sorting Shapes

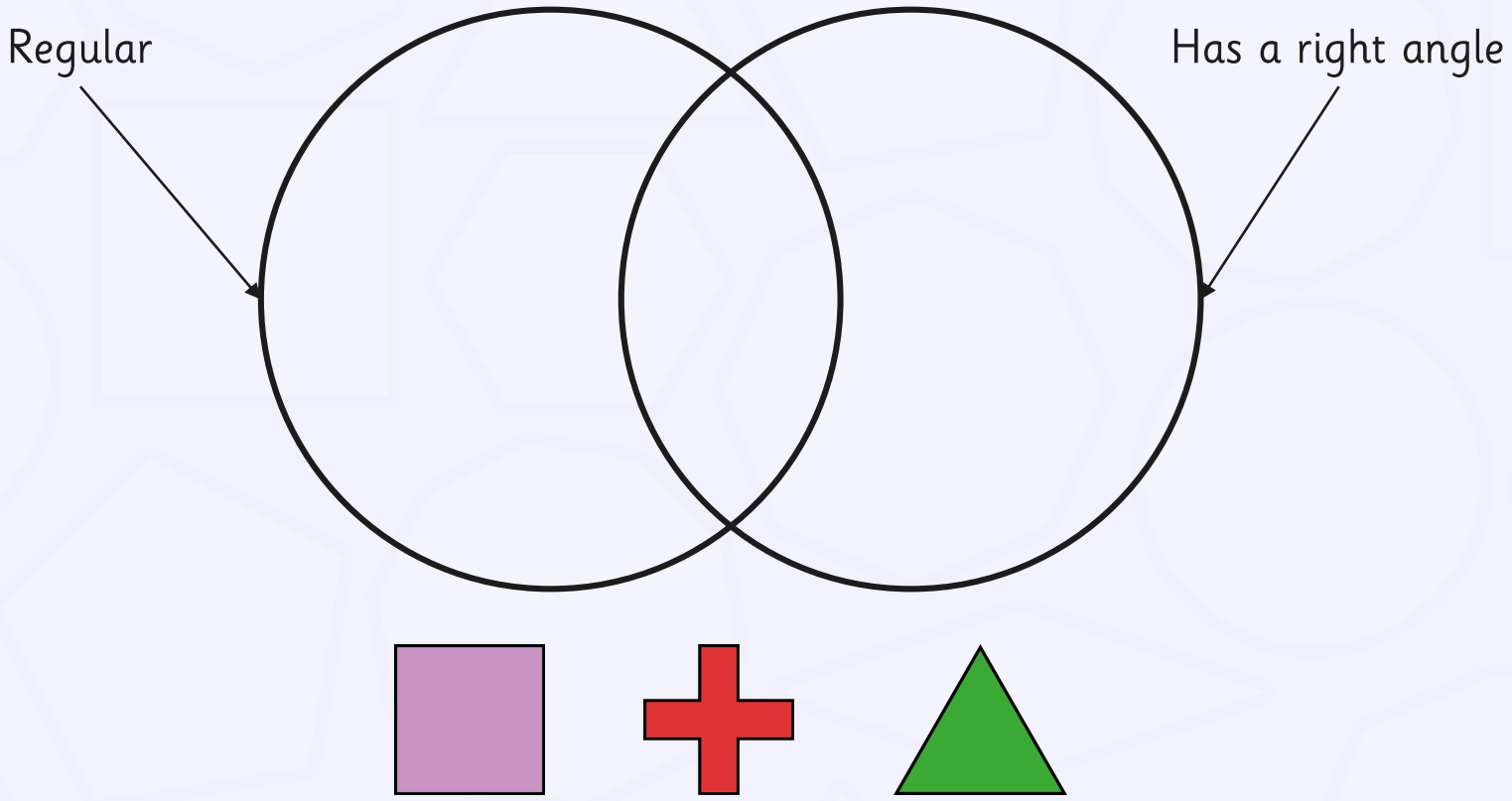

We can sort shapes based on the properties of their lengths and angles using a Venn Diagram.

twinkl.co.uk

Sorting Shapes

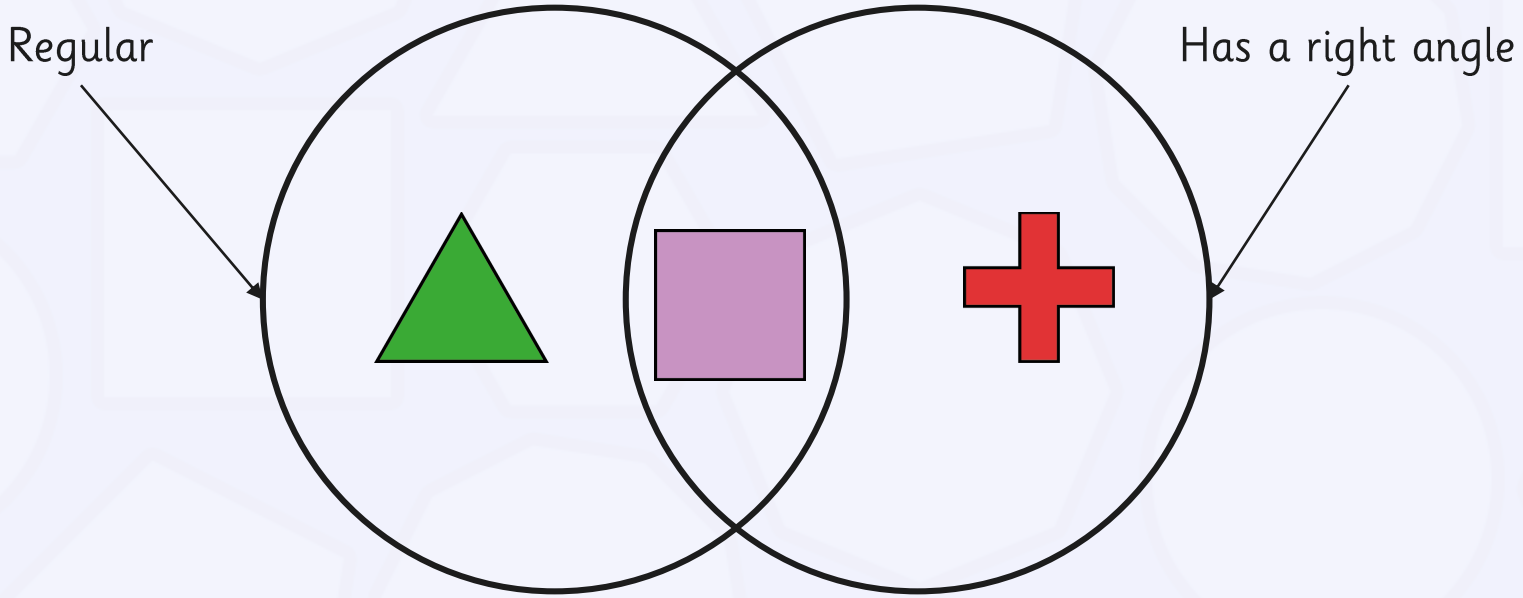

We can sort shapes based on the properties of their lengths and angles using a Venn Diagram.

twinkl.co.uk

Sorting Shapes

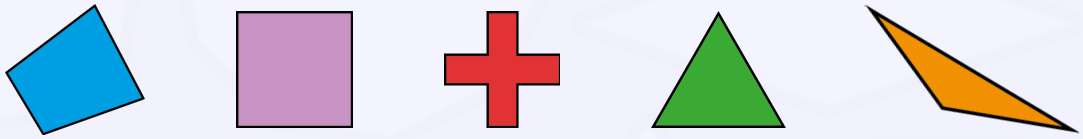

We can also sort shapes based on the properties of their lengths and angles using a Carroll diagram.

	Regular	Irregular
Right Angle		
No Right Angle		

twinkl.co.uk

Sorting Shapes

We can also sort shapes based on the properties of their lengths and angles using a Carroll diagram.

	Regular	Irregular
Right Angle	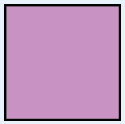	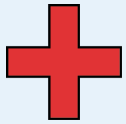
No Right Angle	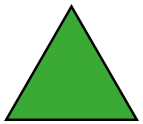	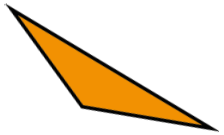 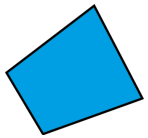

twinkl.co.uk

Quick Quiz

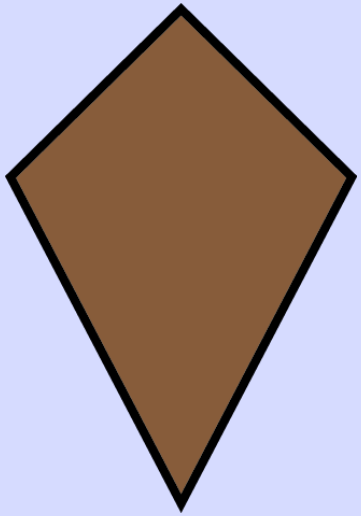

Whole Class

Is this shape **regular** or **irregular**?

twinkl.co.uk

Quick Quiz

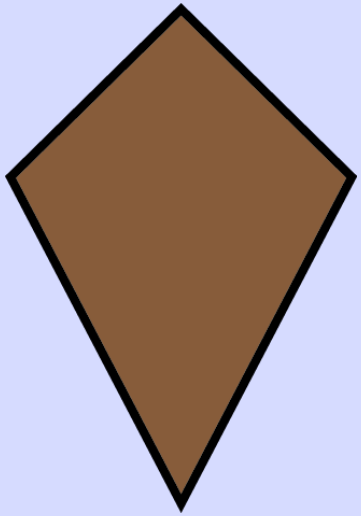

Whole Class

Is this shape **regular** or **irregular**?

Irregular

twinkl.co.uk

Quick Quiz

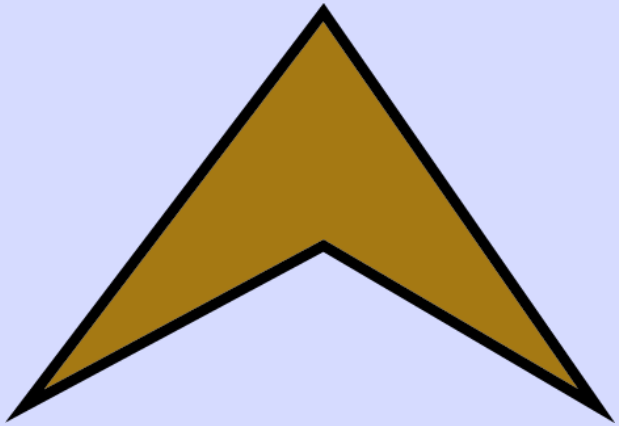

Whole Class

Is this shape **regular** or **irregular**?

twinkl.co.uk

Quick Quiz

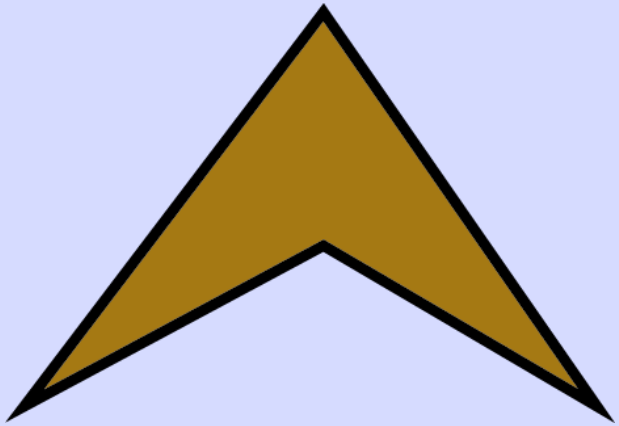

Whole Class

Is this shape **regular** or **irregular**?

Irregular

twinkl.co.uk

Quick Quiz

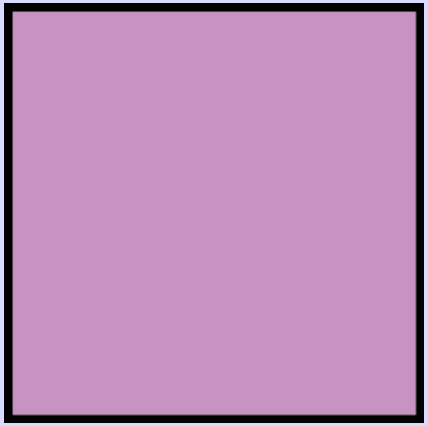

Whole Class

Is this shape **regular** or **irregular**?

twinkl.co.uk

Quick Quiz

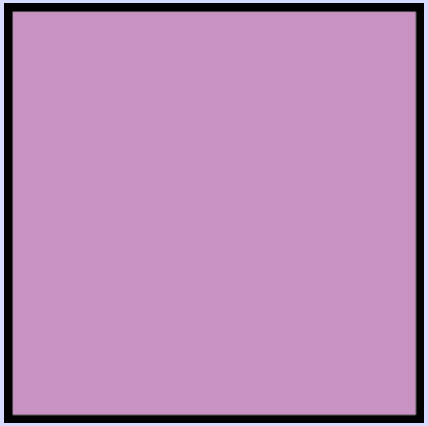

Whole Class

Is this shape **regular** or **irregular**?

Regular

twinkl.co.uk

Quick Quiz

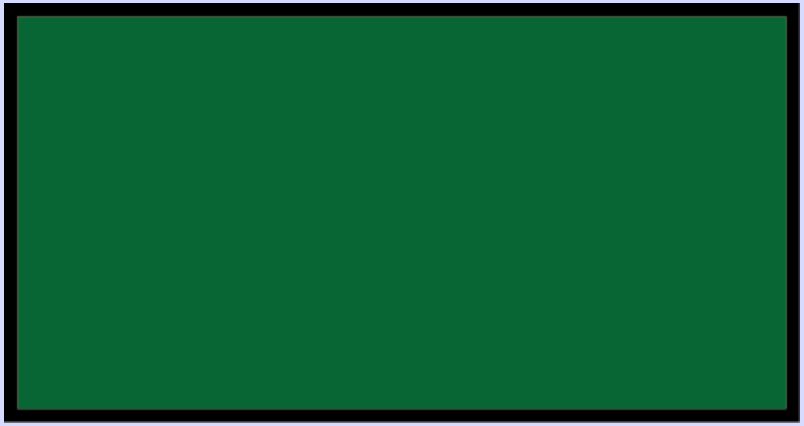

Whole Class

Is this shape **regular** or **irregular**?

twinkl.co.uk

Quick Quiz

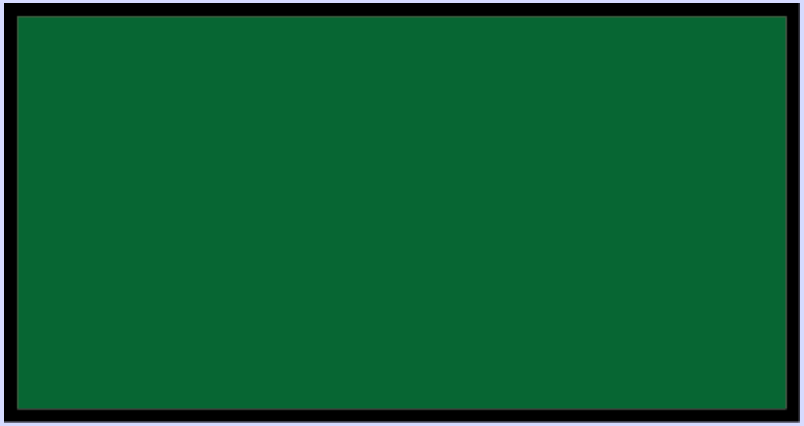

Whole Class

Is this shape **regular** or **irregular**?

Irregular

twinkl.co.uk

Quick Quiz

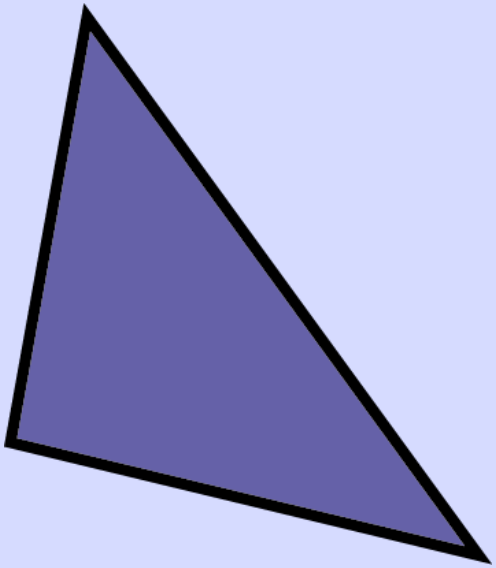

Whole Class

Is this shape **regular** or **irregular**?

twinkl.co.uk

Quick Quiz

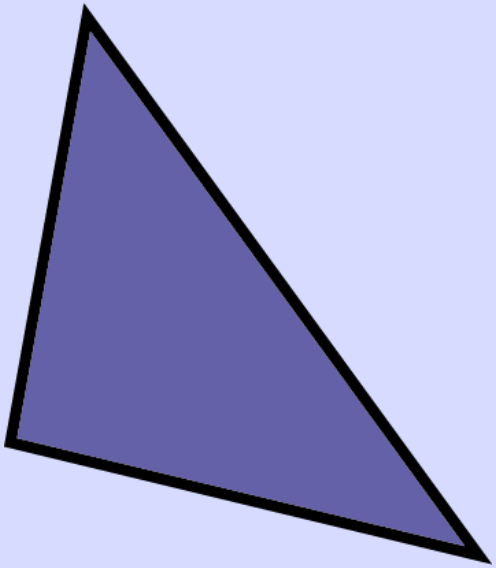

Whole Class

Is this shape **regular** or **irregular**?

Irregular

twinkl.co.uk

Quick Quiz

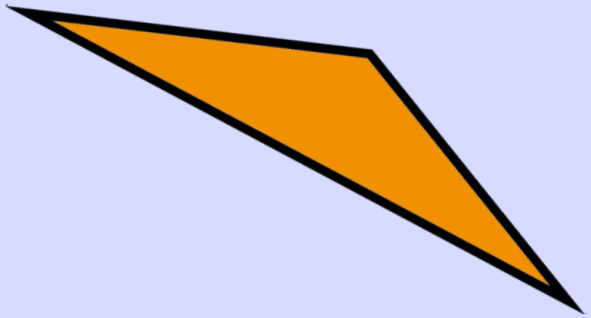

Whole Class

Is this shape **regular** or **irregular**?

twinkl.co.uk

Quick Quiz

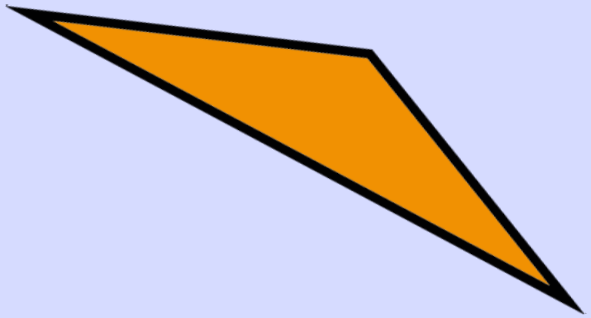

Whole Class

Is this shape **regular** or **irregular**?

Irregular

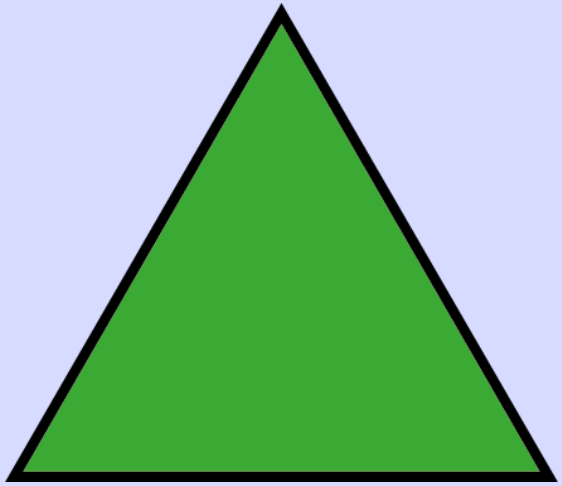

twinkl.co.uk

Quick Quiz

Whole Class

Is this shape **regular** or **irregular**?

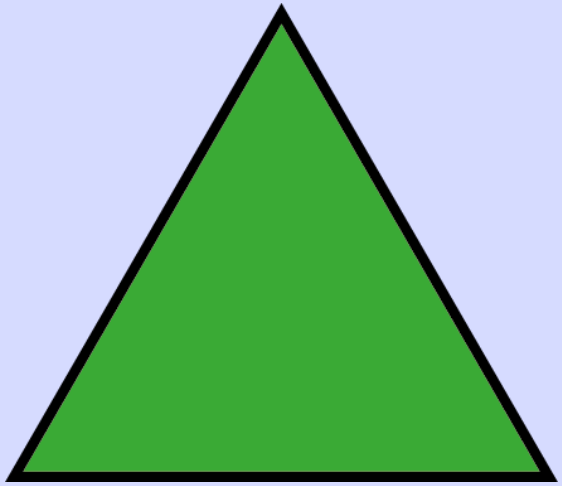

twinkl.co.uk

Quick Quiz

Whole Class

Is this shape **regular** or **irregular**?

Regular

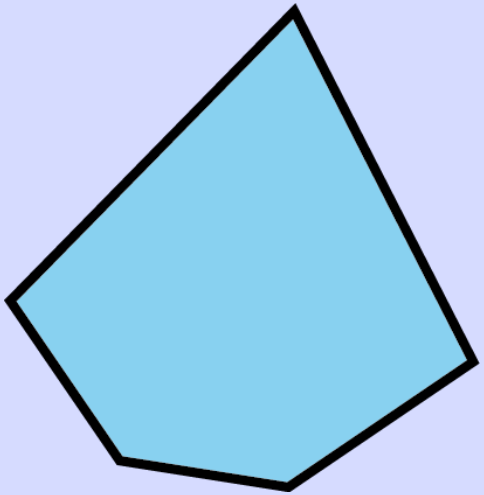

twinkl.co.uk

Quick Quiz

Whole Class

Is this shape **regular** or **irregular**?

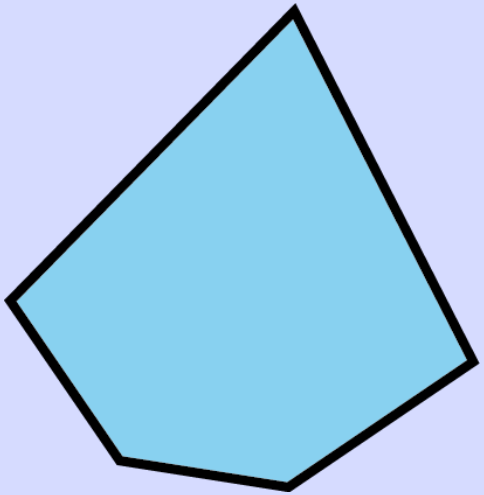

twinkl.co.uk

Quick Quiz

Whole Class

Is this shape **regular** or **irregular**?

Irregular

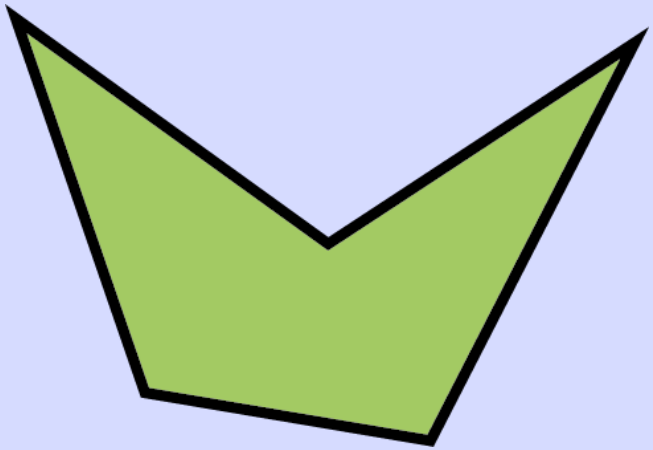

twinkl.co.uk

Quick Quiz

Whole Class

Is this shape **regular** or **irregular**?

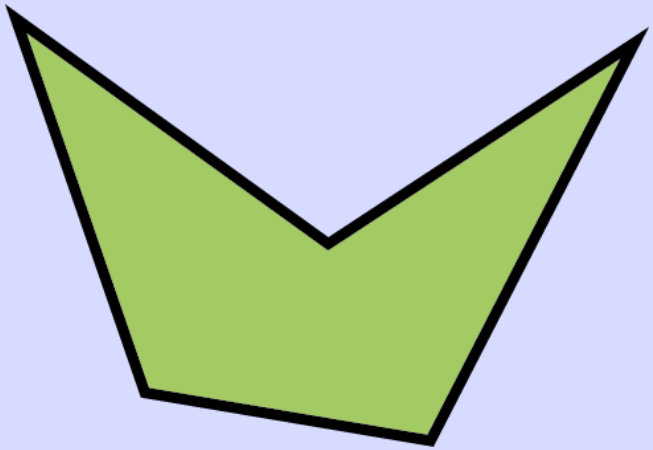

twinkl.co.uk

Quick Quiz

Whole Class

Is this shape **regular** or **irregular**?

Irregular

twinkl.co.uk

Quick Quiz

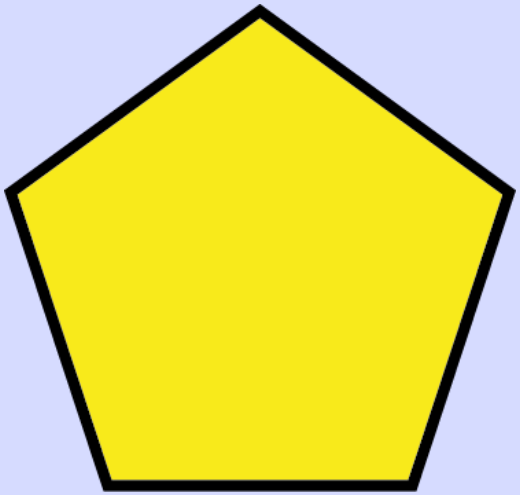

Whole Class

Is this shape **regular** or **irregular**?

twinkl.co.uk

Quick Quiz

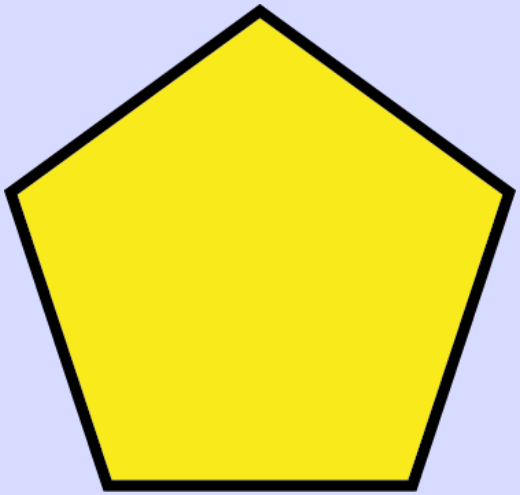

Whole Class

Is this shape **regular** or **irregular**?

Regular

twinkl.co.uk